Teacher.co.ke

THE KENYA NATIONAL EXAMINATIONS COUNCIL
Kenya Certificate of Secondary Education

312/1 **Paper 1**

GEOGRAPHY

Mar. 2022 – 2¾ hours

Name ..... **Index Number** .....

Candidate's Signature ..... **Date** .....

Instructions to candidates

(a) Write your name and index number in the spaces provided above.
(b) Sign and write the date of examination in the spaces provided above.
(c) This paper consists of two sections; **A** and **B**.
(d) Answer **all** the questions in section **A**.
(e) Answer **question 6** and any other **two** questions from section **B**.
(f) Answers **must** be written in the spaces provided at the end of question 10.
(g) **This paper consists of 20 printed pages.**
(h) **Candidates should check the question paper to ascertain that all the pages are printed as indicated and that no questions are missing.**
(i) **Candidates should answer the questions in English.**

For Examiner's Use Only

Section	Questions	Maximum Score	Candidate's Score
A	1–5	25	
B	6	25	
		25	
		25	
		Total Score	

B036

Download this and other FREE materials from https://teacher.co.ke/notes

© 2021 The Kenya National Examinations Council

Teacher.co.ke

SECTION A

*Answer **all** the questions in this section.*

1. (a) Apart from dew, name **three** other forms of precipitation. (3 marks)

   (b) State **two** conditions necessary for the formation of dew. (2 marks)

2.

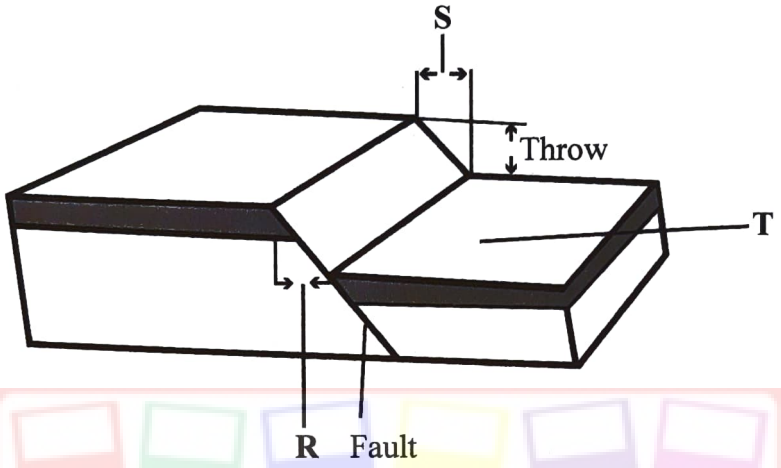

The diagram below represents crustal rocks that have undergone the process of faulting. Use it to answer question 2 (a).

   (a) Name the parts marked **R, S** and **T**. (3 marks)

   (b) Give **two** processes by which rift valleys are formed. (2 marks)

3. (a) Name the **two** layers of discontinuity in the internal structure of the earth. (2 marks)

   (b) Give **three** characteristics of the SIMA layer. (3 marks)

4. (a) What is an iceberg? (2 marks)

   (b) List **three** erosional features found in glaciated lowlands. (3 marks)

5. (a) Identify **two** types of soil by texture. (2 marks)

   (b) State **three** ways in which humus contributes to the quality of soil. (3 marks)

047
B036
Download this and other FREE materials from https://teacher.co.ke/notes

Teacher.co.ke

SECTION B

*Answer **question 6** and any other **two** questions from this section.*

6. Study the map of Nyeri 1:50,000 (sheet 120/4) provided and answer the following questions.

(a) (i) Identify the **two** types of scales used in the map. (2 marks)

(ii) Give the **six** figure grid reference of the trigonometrical station 120TT27 in the North Western part of the area covered by the map. (2 marks)

(b) Measure the length of the all weather road loose surface (E583) from Easting 57 to Easting 66. Give your answer in kilometres. (2 marks)

(c) Draw a rectangle 12 cm by 16 cm to represent the area enclosed by Eastings 64 and 67, and Northings 51 and 55. (1 mark)

On the rectangle, mark and name each of the following:

(i) Nyeri hill forest (1 mark)

(ii) River Chanya (1 mark)

(iii) Trigonometrical station 120T 19 (1 mark)

(iv) Kagundu School. (1 mark)

(d) Describe the distribution of natural vegetation in the area covered by the map. (8 marks)

(e) Citing evidence from the map, identify **three** economic activities carried out in the area covered by the map. (6 marks)

Download this and other FREE materials from https://teacher.co.ke/notes

Teacher.co.ke

7. (a) (i) Give **three** components of the solar system. (3 marks)

(ii) State **three** weaknesses of the Passing Star theory. (3 marks)

(b) (i) What is the local time at Kinshasa 15 °E when the local time at Malindi 40 °E, is 12.00 noon? (3 marks)

(ii) Give **two** reasons why the earth has a spherical shape. (2 marks)

(iii) State **three** effects of revolution of the Earth around the Sun. (3 marks)

(c) (i) Apart from the core, list the other **four** main layers of the earth's structure. (4 marks)

(ii) State **three** characteristics of the inner core of the earth. (3 marks)

(iii) Explain why the interior of the earth is hot. (4 marks)

8. (a) (i) Name **two** saline lakes that are found in Kenya. (2 marks)

(ii) Give **four** reasons why some lakes in the rift valley are saline. (4 marks)

(b) (i) Apart from cirque lake, list **two** other lakes that are formed through glaciation process. (2 marks)

(ii) Describe the formation of a cirque lake. (5 marks)

(c) Explain **four** positive effects of lakes to human activities. (8 marks)

(d) Your class is planning to carry out a field study on economic uses of a nearby lake.

(i) Give **two** reasons why they would require a route map. (2 marks)

(ii) List **two** methods of data collection they are likely to use. (2 marks)

Download this and other FREE materials from https://teacher.co.ke/notes

B036

Teacher.co.ke

9. (a) (i) What is Karst scenery? (2 marks)

(ii) Give **four** conditions necessary for the development of Karst scenery. (4 marks)

(b)

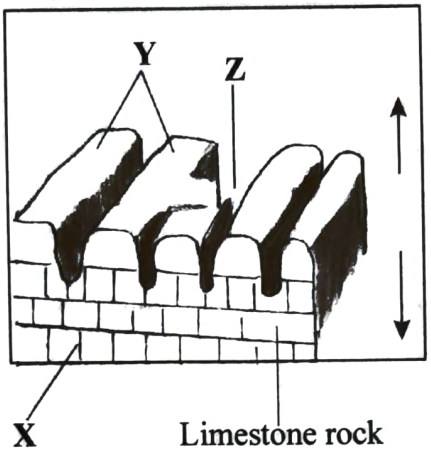

The diagram below shows surface features in a limestone area. Use it to answer question 9(b)(i).

(i) Name the features marked **X, Y** and **Z**. (3 marks)

(ii) Describe how the following Karst scenery features are formed.

I. Stalagmite (5 marks)

II. Polje. (5 marks)

(c) Explain **three** reasons why there are few settlements on the Karst scenery. (6 marks)

10. (a) (i) Name the **three** major deserts in Africa. (3 marks)

(ii) Give **two** reasons why wind action is distinct in hot deserts. (2 marks)

(b) Describe the processes through which wind transports its load. (6 marks)

(c) Describe how the following desert features are formed.

I. Oasis (4 marks)

II. Wadi. (4 marks)

(d) Explain the significance of desert features to human activities. (6 marks)

Download this and other FREE materials from https://teacher.co.ke/notes

Teacher.co.ke

Download this and other FREE materials from https://teacher.co.ke/notes

B036

Teacher.co.ke

Download this and other FREE materials from https://teacher.co.ke/notes

Teacher.co.ke

047

B036

Download this and other FREE materials from https://teacher.co.ke/notes

THIS IS THE LAST PRINTED PAGE.